Name: _____ Date:

Multiplying by 10

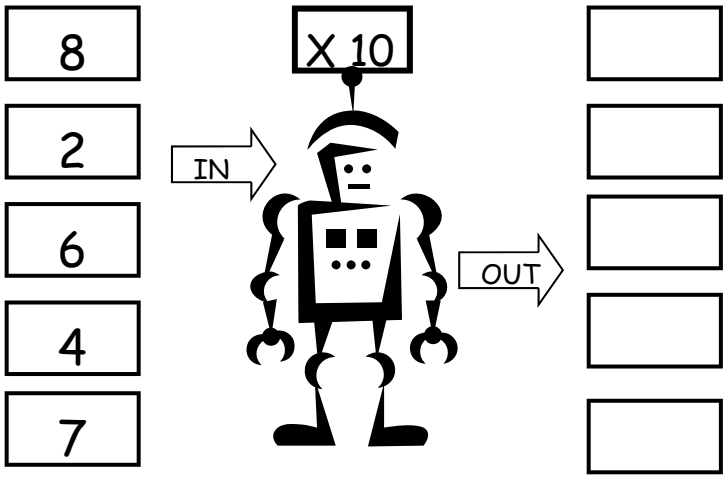

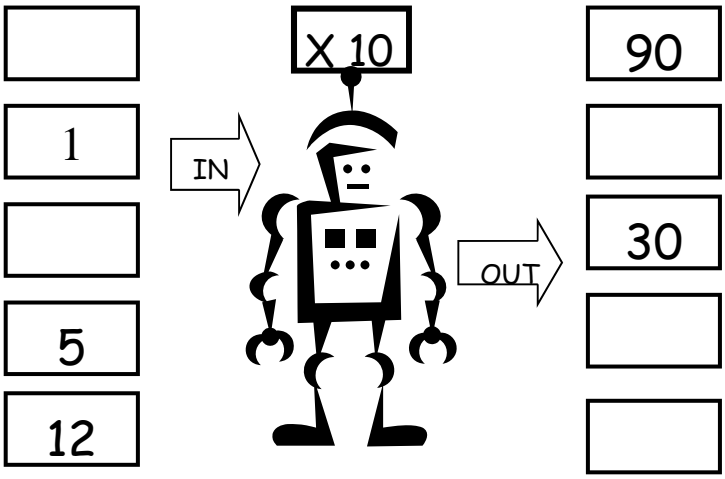

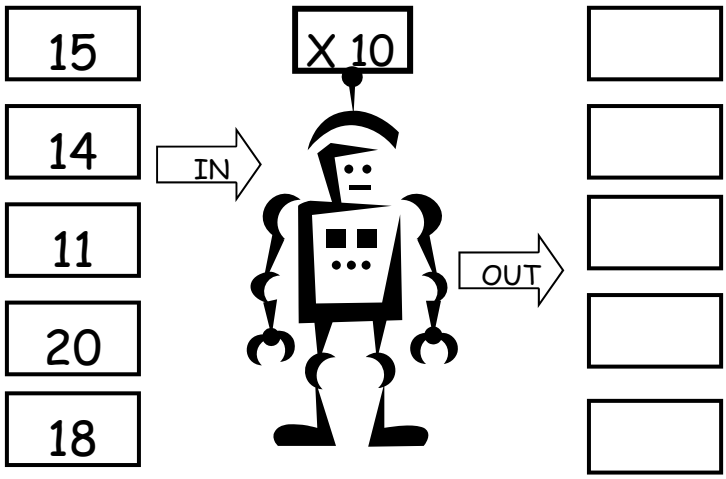

These robots multiply all numbers by 10. Can you fill in the missing numbers and then make up some of your own?

Name: _____ Date:

Multiplying by 10

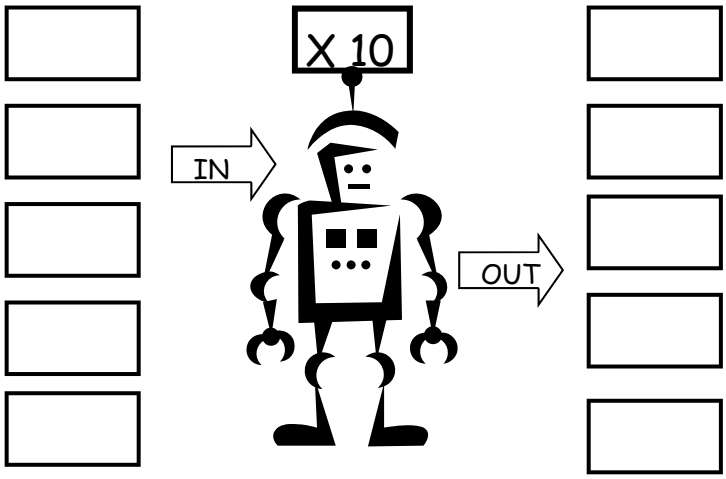

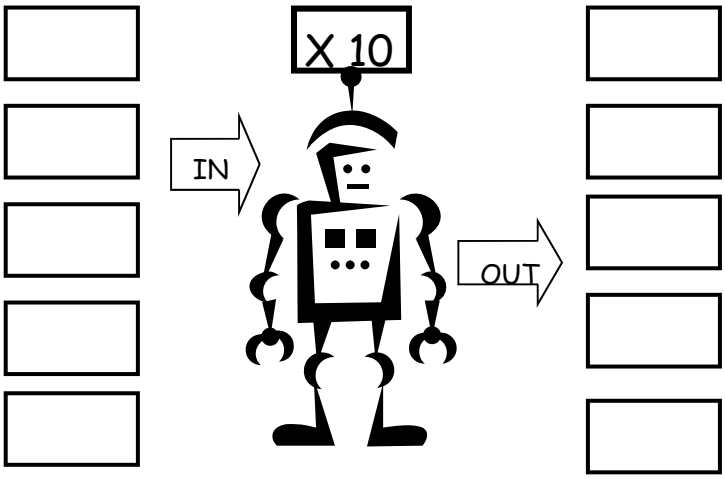

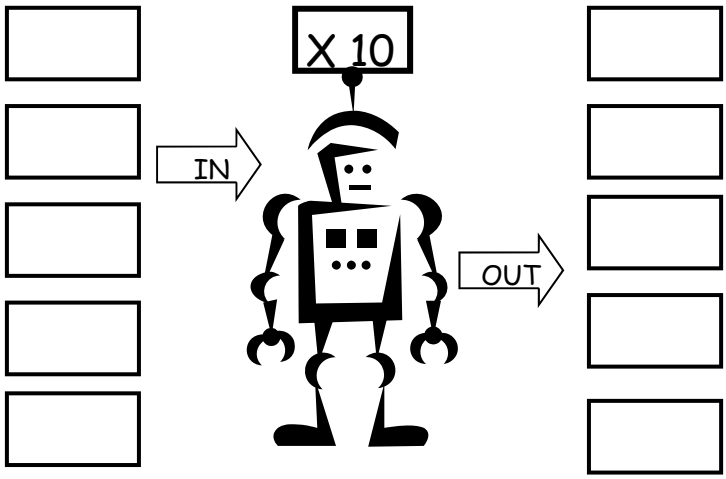

These robots multiply all numbers by 10. Can you fill in the missing numbers and then make up some of your own?

Name: _____ Date:

Multiplying by 10,100 and 1000

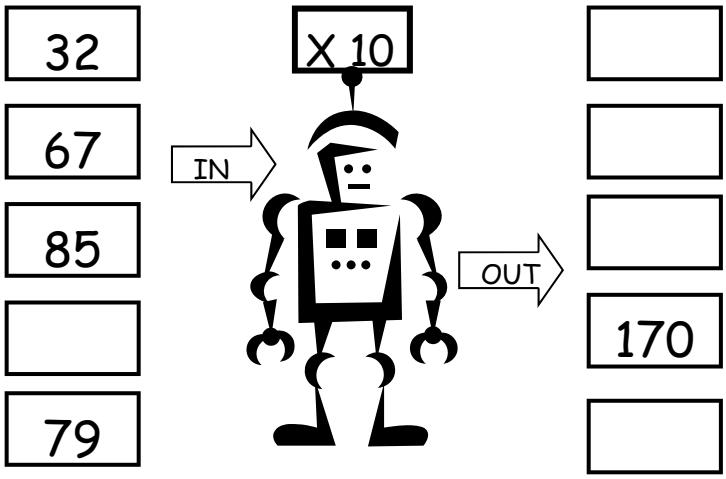

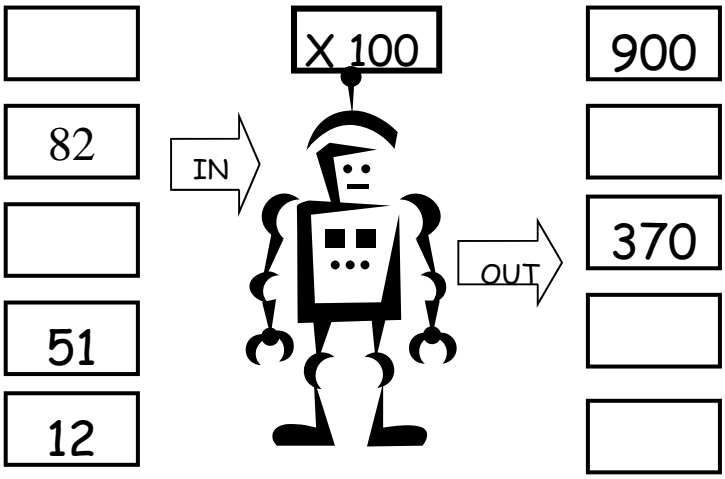

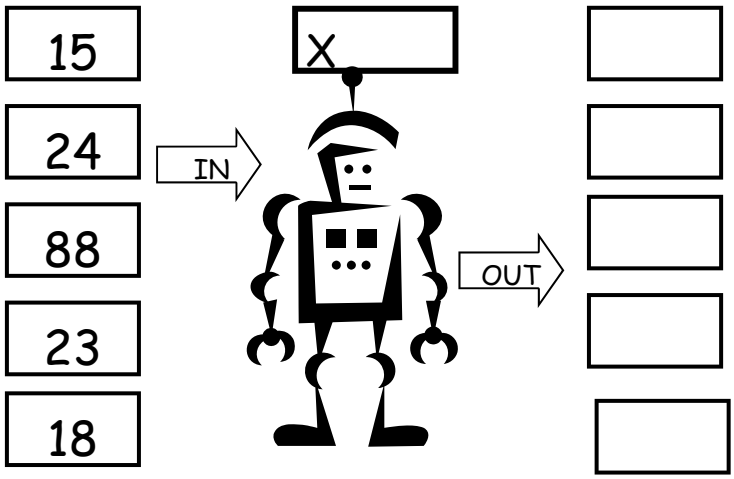

Can you fill in the missing numbers
and then make up some of your own?

Name: _____ Date:

Multiplying by 10,100 and 1000

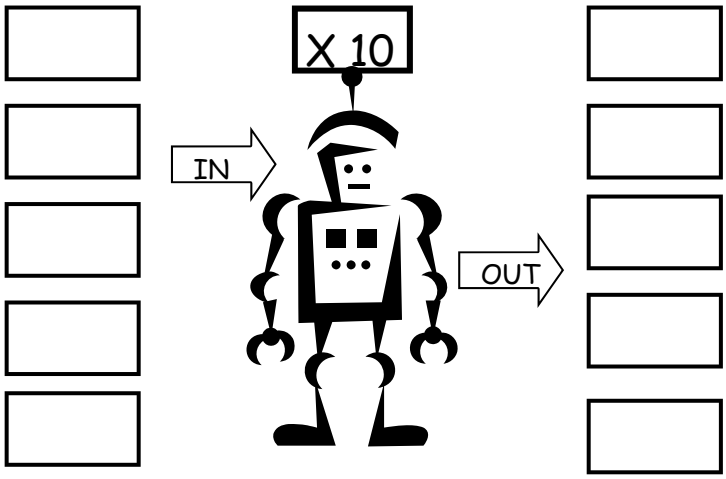

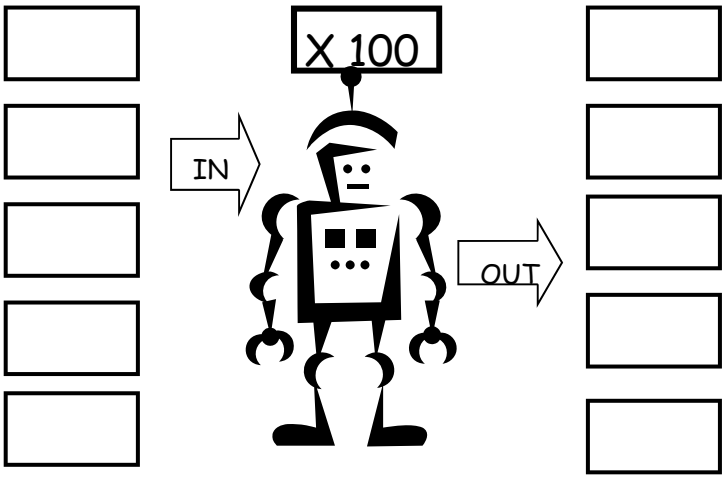

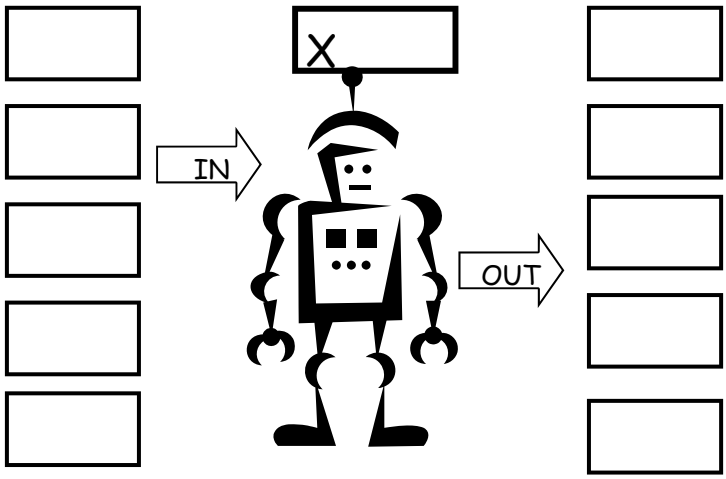

Name: _____ Date:

Multiplying by 10, 100 and 1000

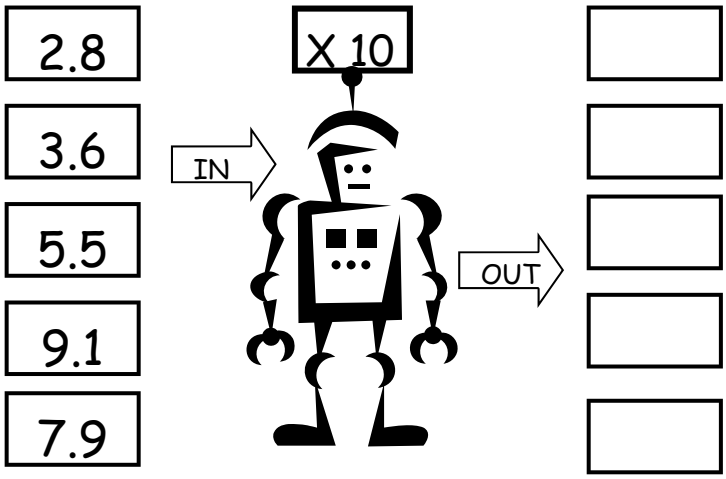

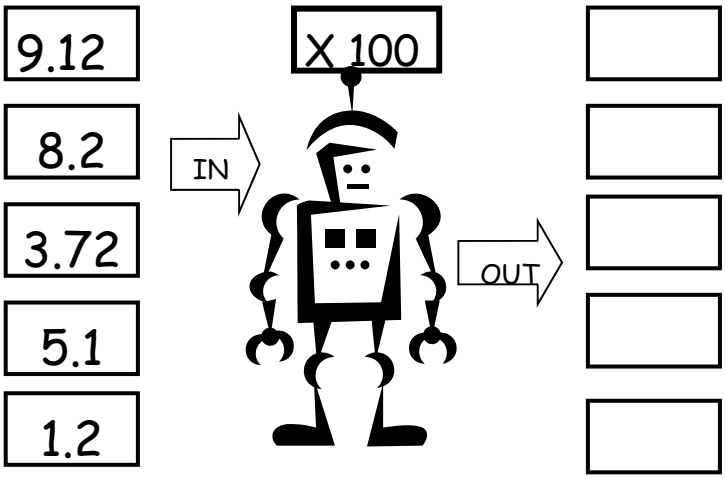

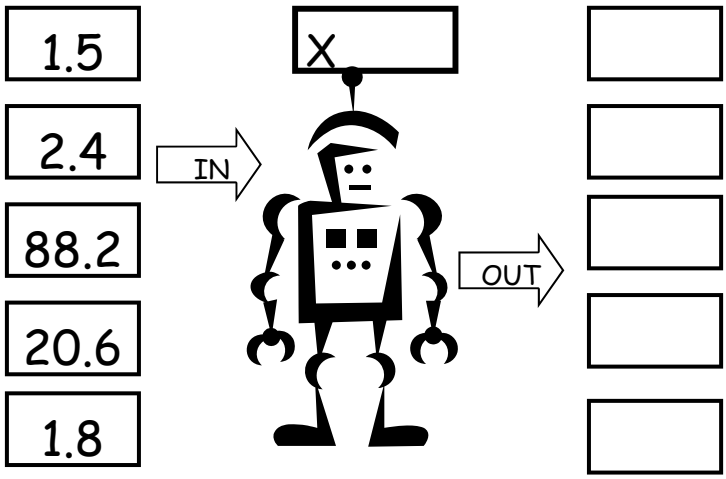

Can you fill in the missing numbers
and then make up some of your own?